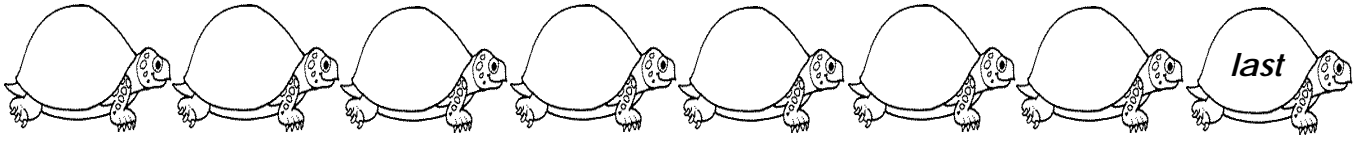

Identify the ordinal name for the last turtle, the first one is done for you.

Name:_____

1.)

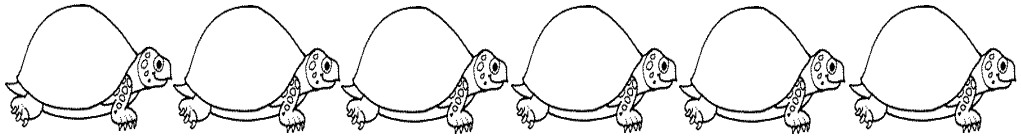

eighth 8th

2.)

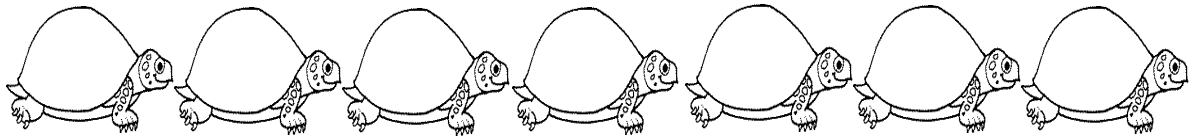

3.)

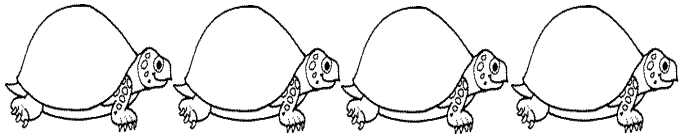

4.)

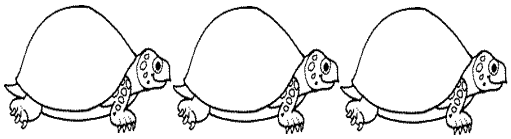

5.)